# Kun jij het vogeltje na tekenen?

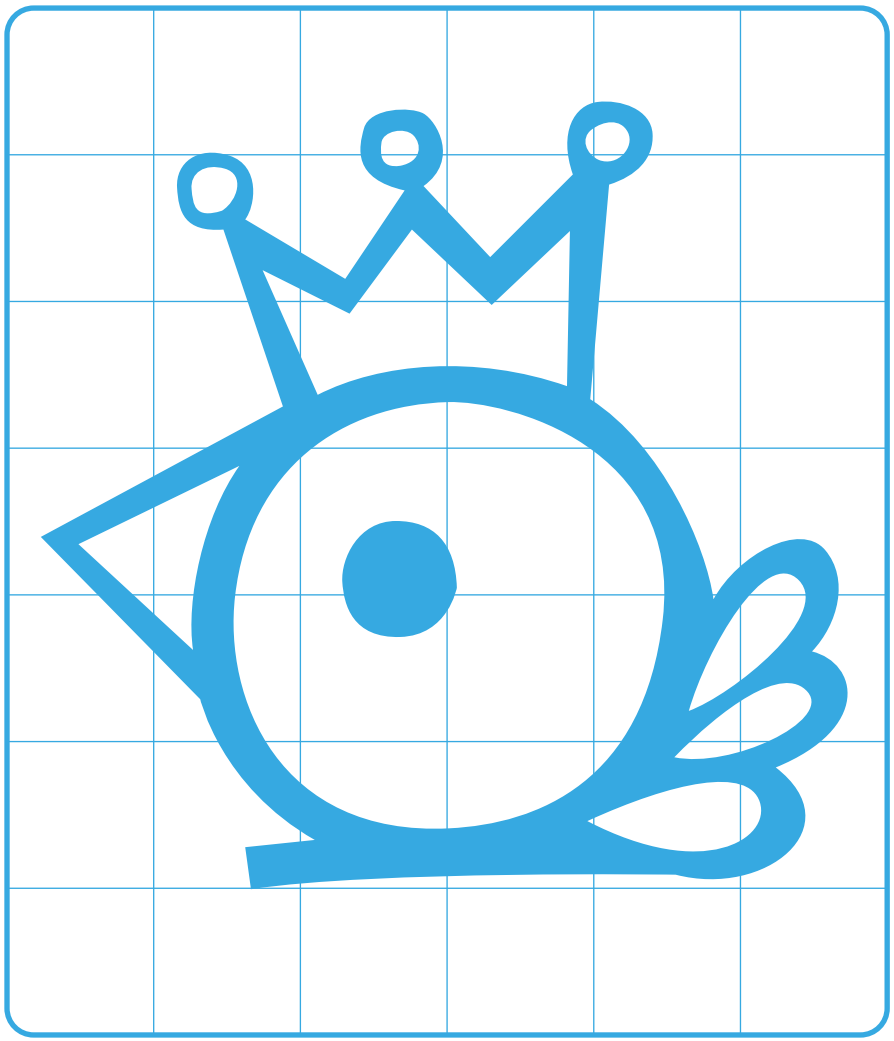

# Reken spelletje

+ −

8 ○ 2 ○ 4 = 6

7 ○ 1 ○ 3 = 9

3 ○ 4 ○ 5 = 12

8 ○ 5 ○ 4 = 7

6 ○ 6 ○ 4 = 8

# Vind de juiste schaduw

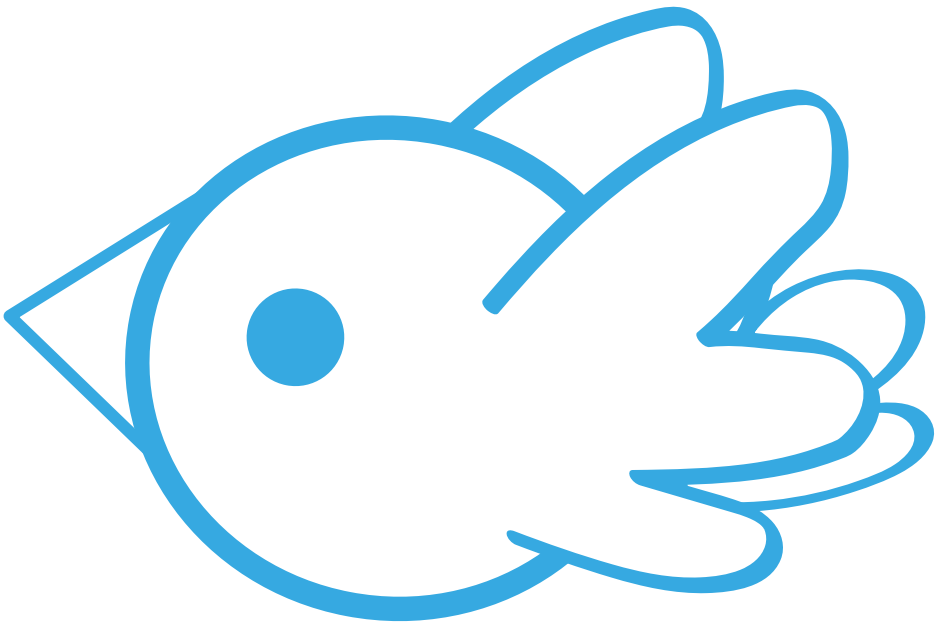

a.

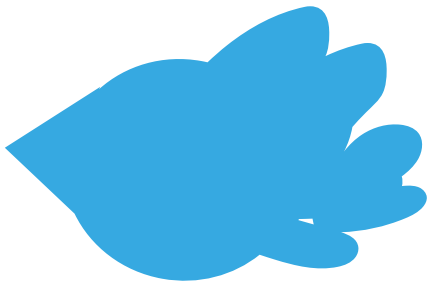

b.

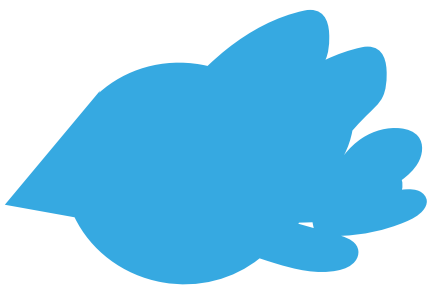

c.

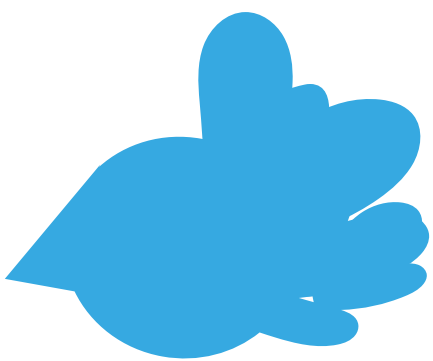

# Maak Willem af

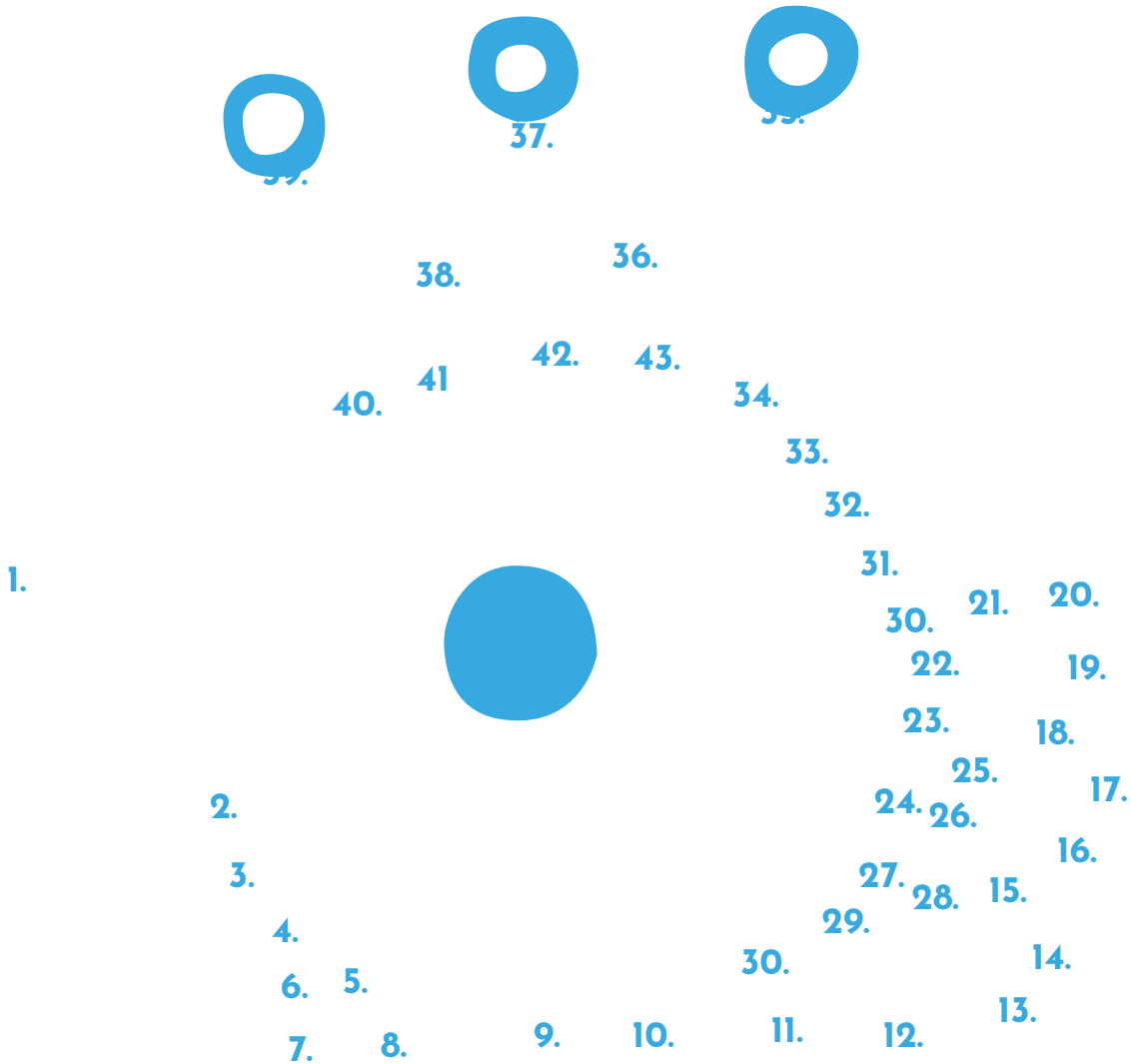

# Hoe moet het vogeltje vliegen?

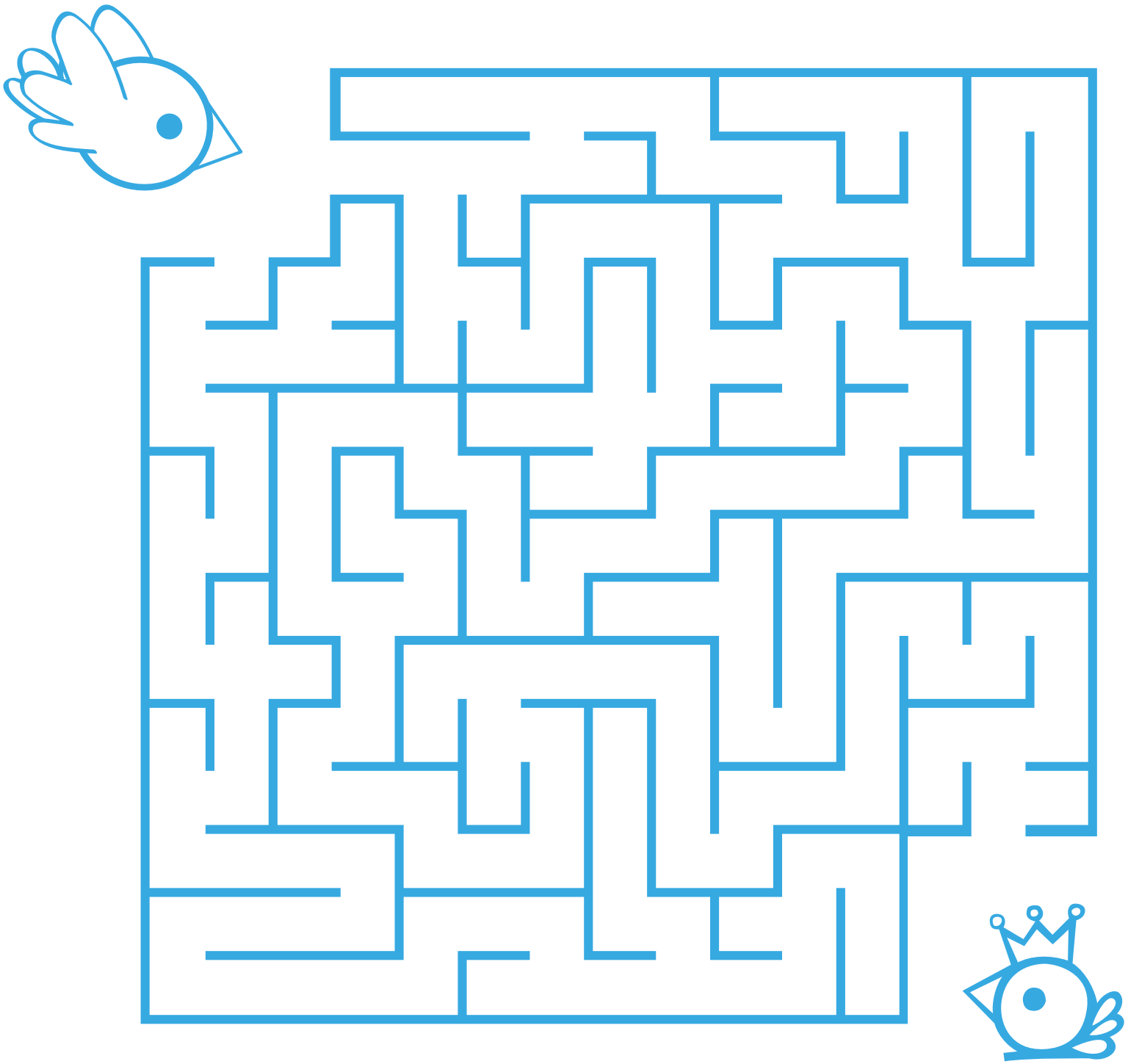

# Rebus

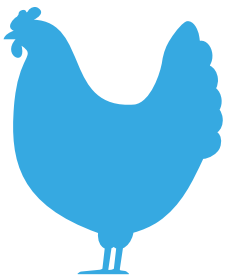

p=n+d

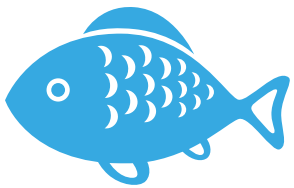

-v

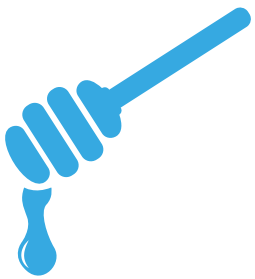

h=k